Name _____

I Know My Colors

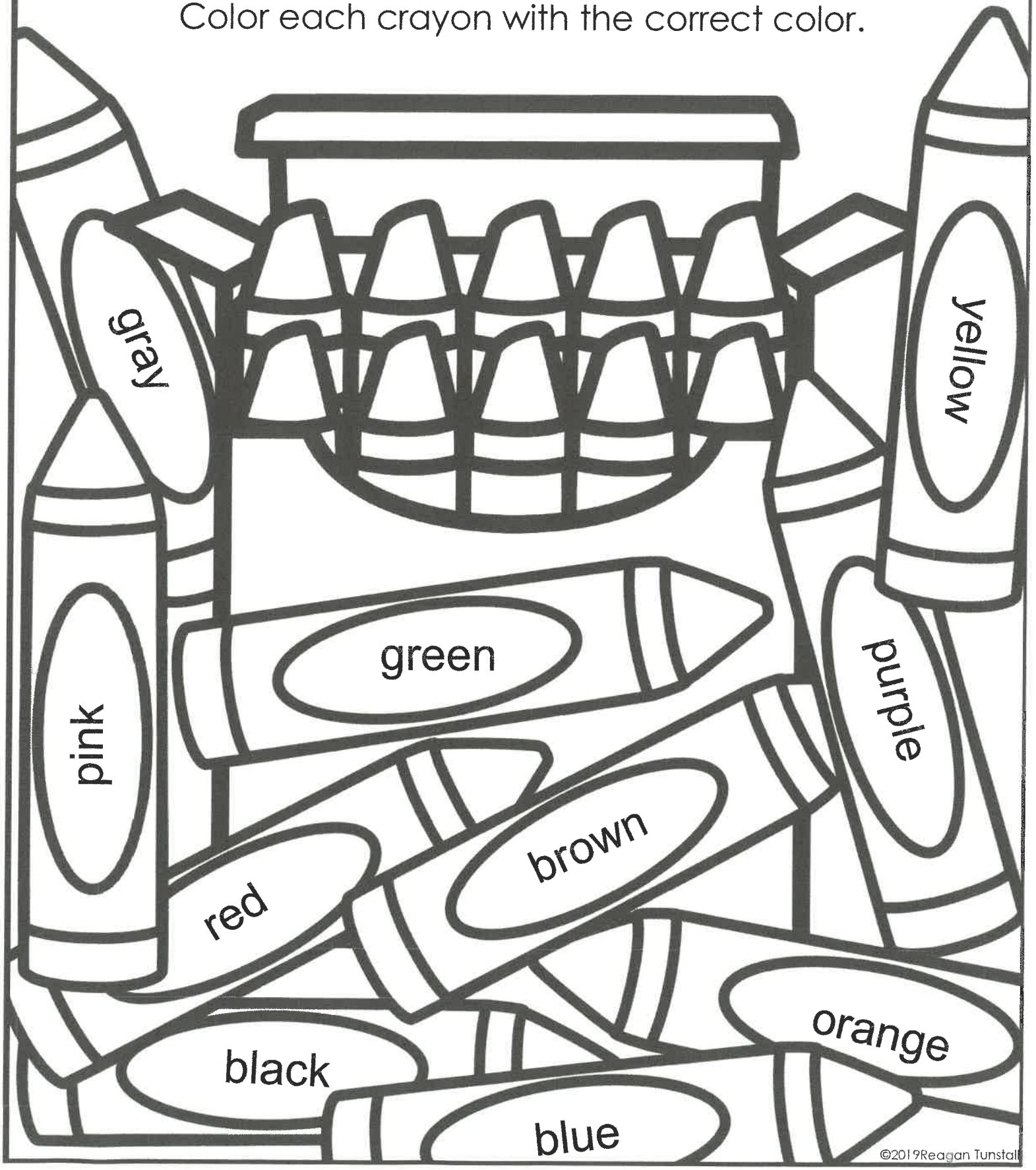

Color each crayon with the correct color.

©2019Reagan Tunstall

Name _____

Lowercase Alphabet Master

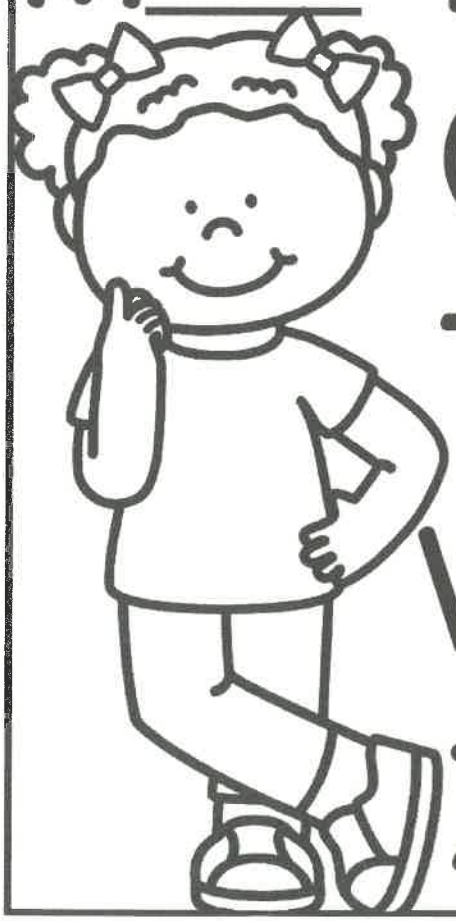

Write the lowercase letter next to the uppercase letter.

A ____	B ____	C ____	D ____
E ____	F ____	G ____	H ____
I ____	J ____	K ____	L ____
M ____	N ____	O ____	P ____
	Q ____	R ____	S ____
	T ____	U ____	V ____
	W ____	X ____	Y ____
	Z ____		

©2019Reagan Tunstall

Name _____

Uppercase Alphabet Master

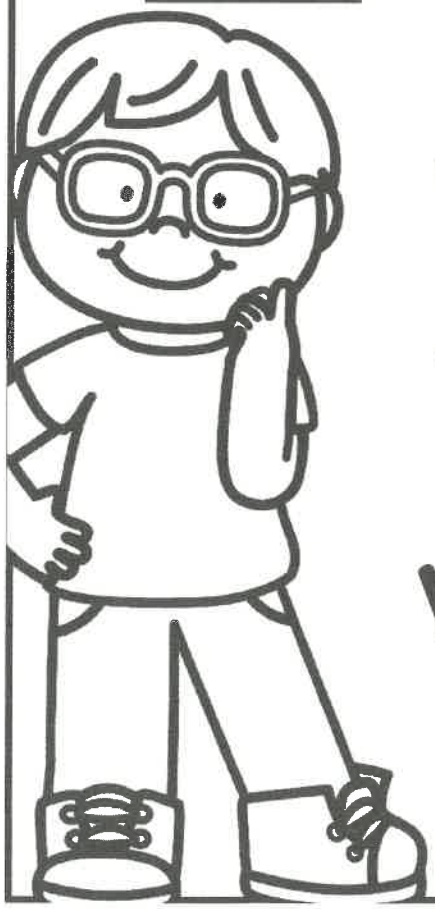

Write the uppercase letter next to the lowercase letter.

a ____	b ____	c ____	d ____
e ____	f ____	g ____	h ____
i ____	j ____	k ____	l ____
m ____	n ____	o ____	p ____
	q ____	r ____	s ____
	t ____	u ____	v ____
	w ____	x ____	y ____
	z ____		

©2019Reagan Tunstall

Name _____

Number Writing

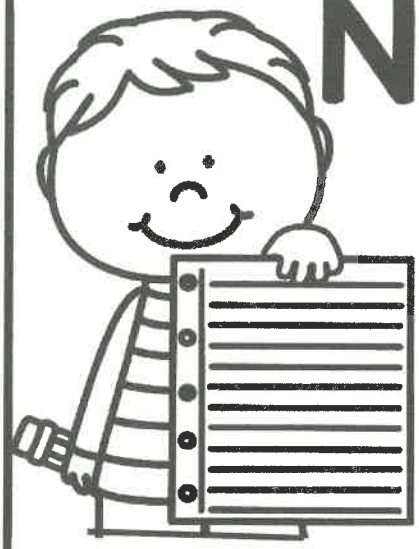

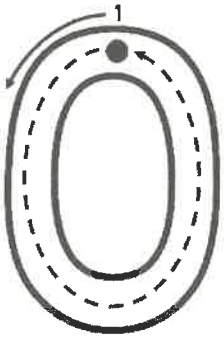

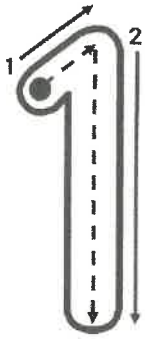

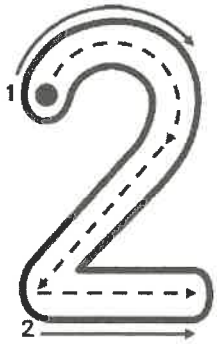

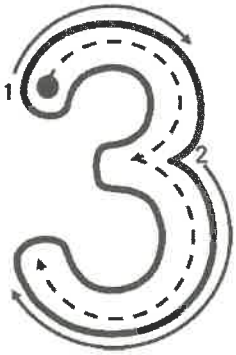

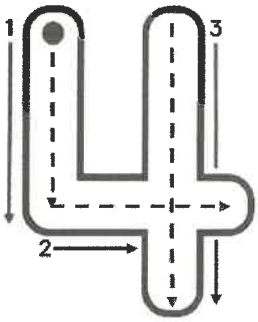

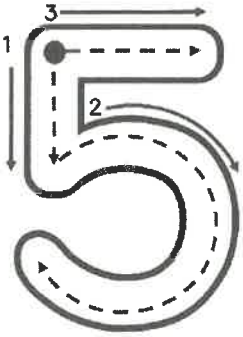

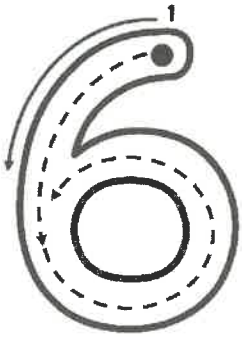

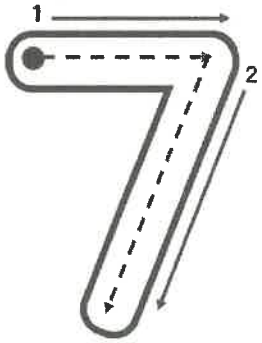

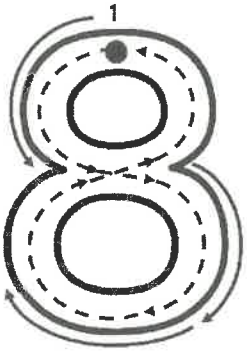

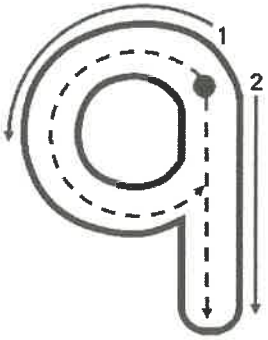

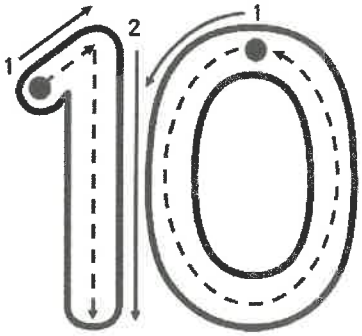

Print each number using correct formation.

©2019Reagan Tunstall

Name

Number Writing

Print each number 4 times using correct formation.

0

1

2

3

4

5

©2019Reagan Tunsta

Name

Number Writing

Print each number 4 times using correct formation.

6

7

8

9

10

©2019 Reagan Tunstal

Name: _____ Date: _____

Color by Number Butterfly

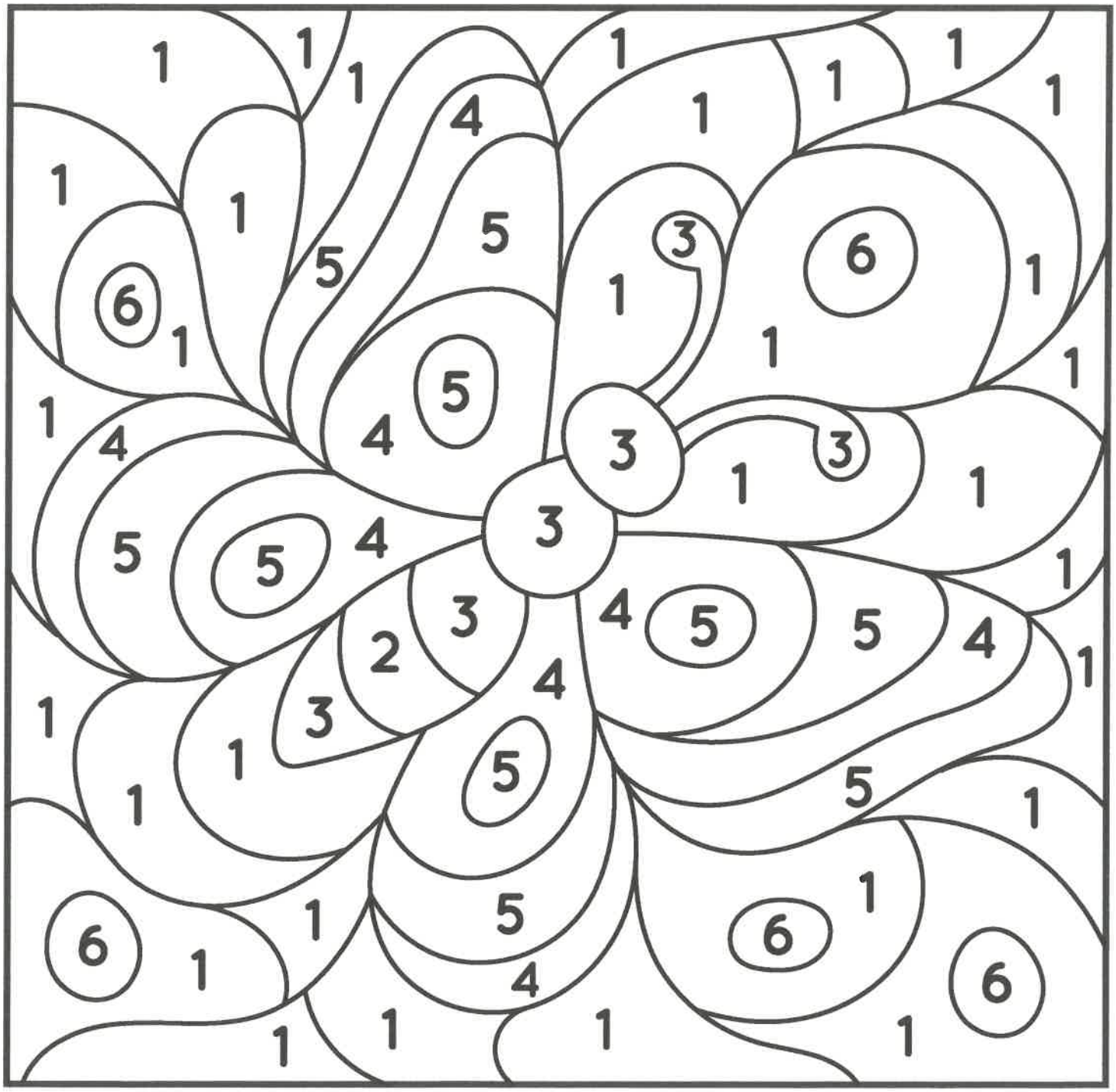

Directions: *Use the color key below to reveal the beautiful butterfly.*

1 = Green 2 = Orange 3 = Brown
4 = Blue 5 = Purple 6 = Yellow

© 2007 - 2021 Education.com

Math
Numbers

Number Match Up

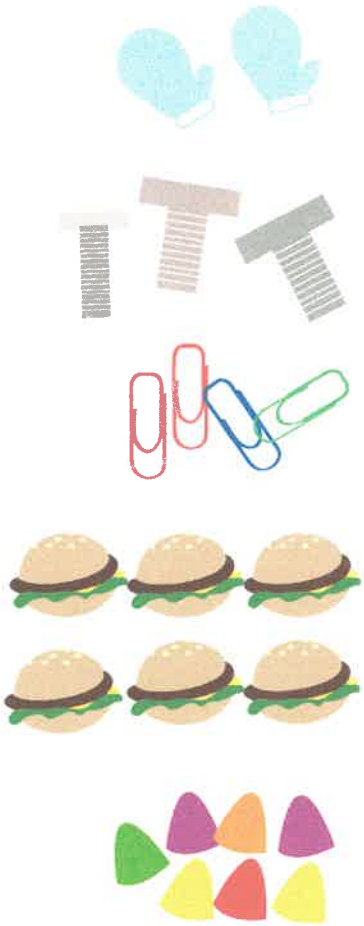

Draw a line to match each number with the correct group of items.

4

7

3

6

2

Now write the numbers that match the words below.

One	Five	Nine

education.com Copyright © 2010-2011 by Education.com

Busy Bees!

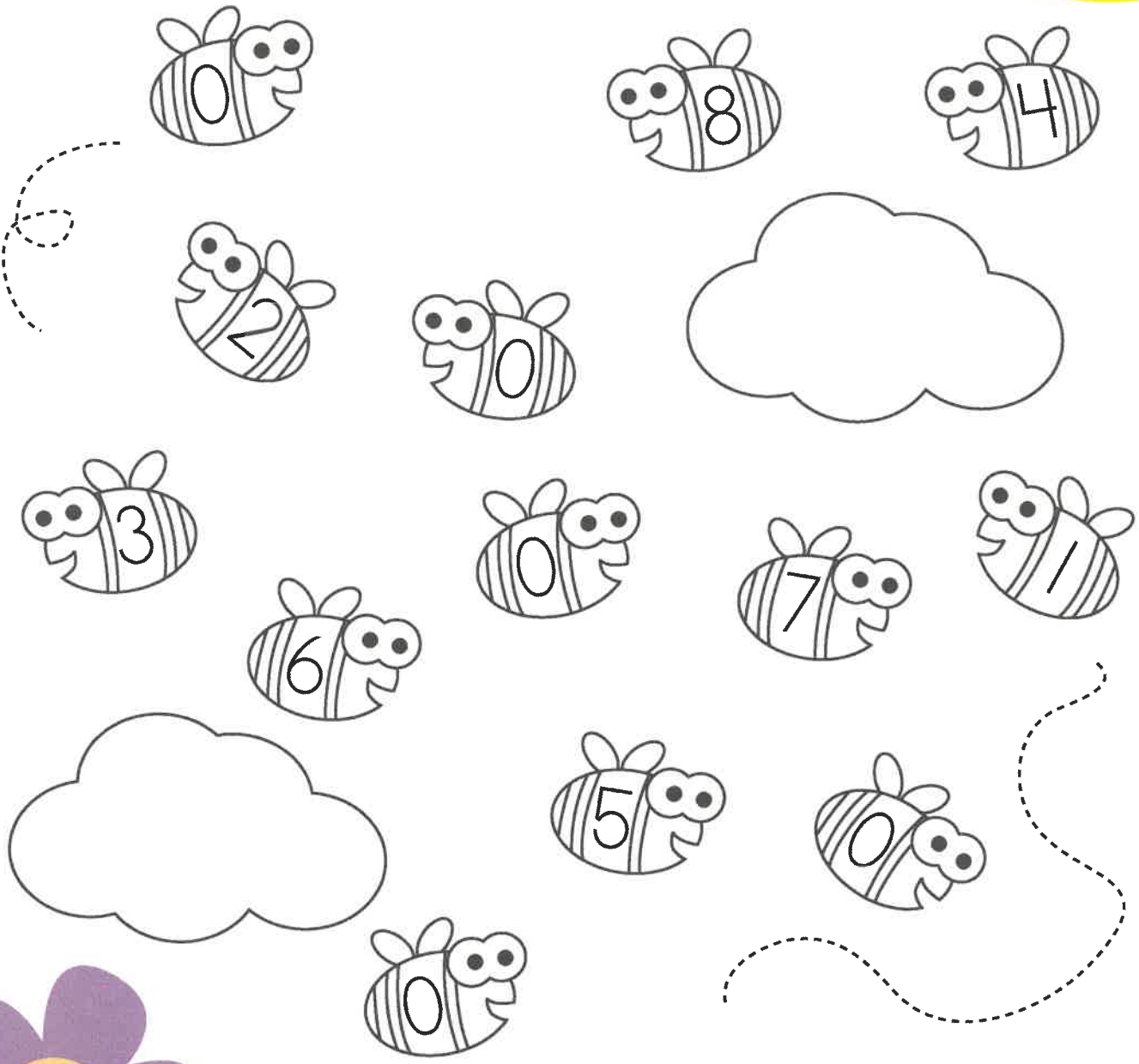

Look at all of the busy bees!
Color the bees with the number 0.

How many bees with the number 0 did you find? _____

Created by : education.com

Count 'N Color

Color the correct number of objects shown

5

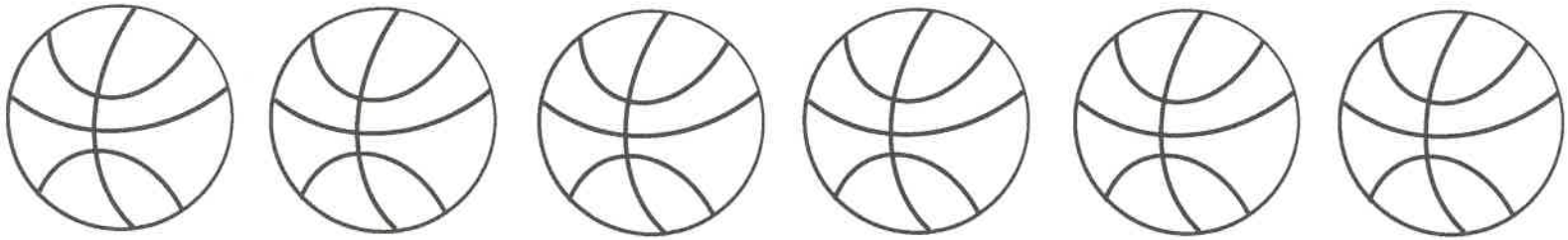

3

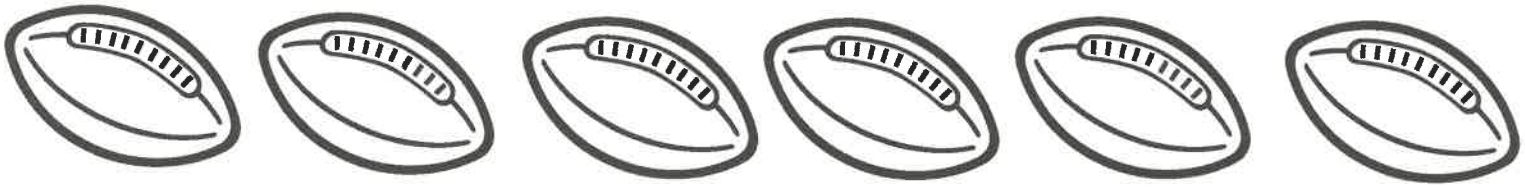

4

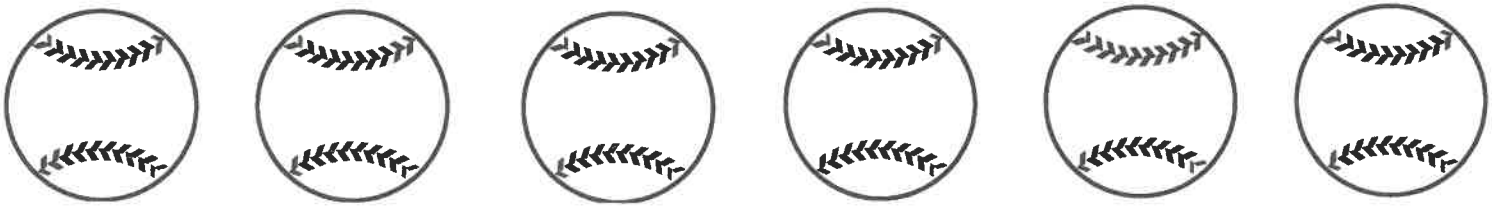

Education.com

Find worksheets, games, lessons & more at education.com/resources

© 2007 - 2021 Education.com

Count 'N Color

Color the correct number of objects shown

7

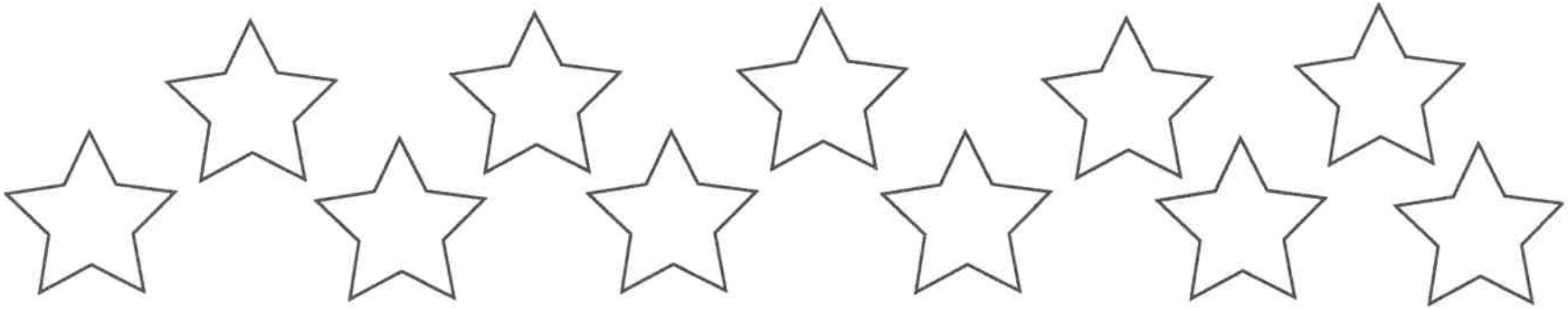

9

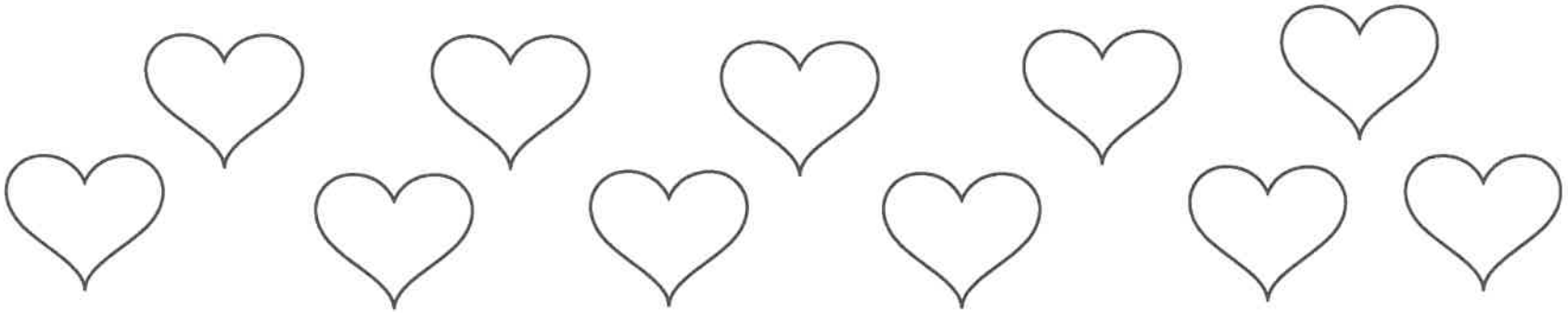

6

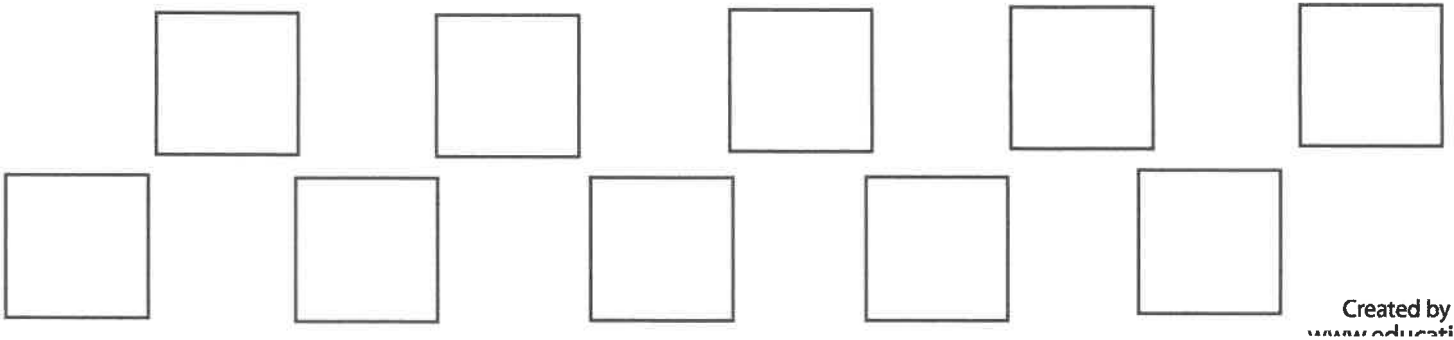

Created by : education.com
www.education.com/worksheet
opyright 2008-2009 Education.com

Starry Sky

There are so many stars in the sky at night!

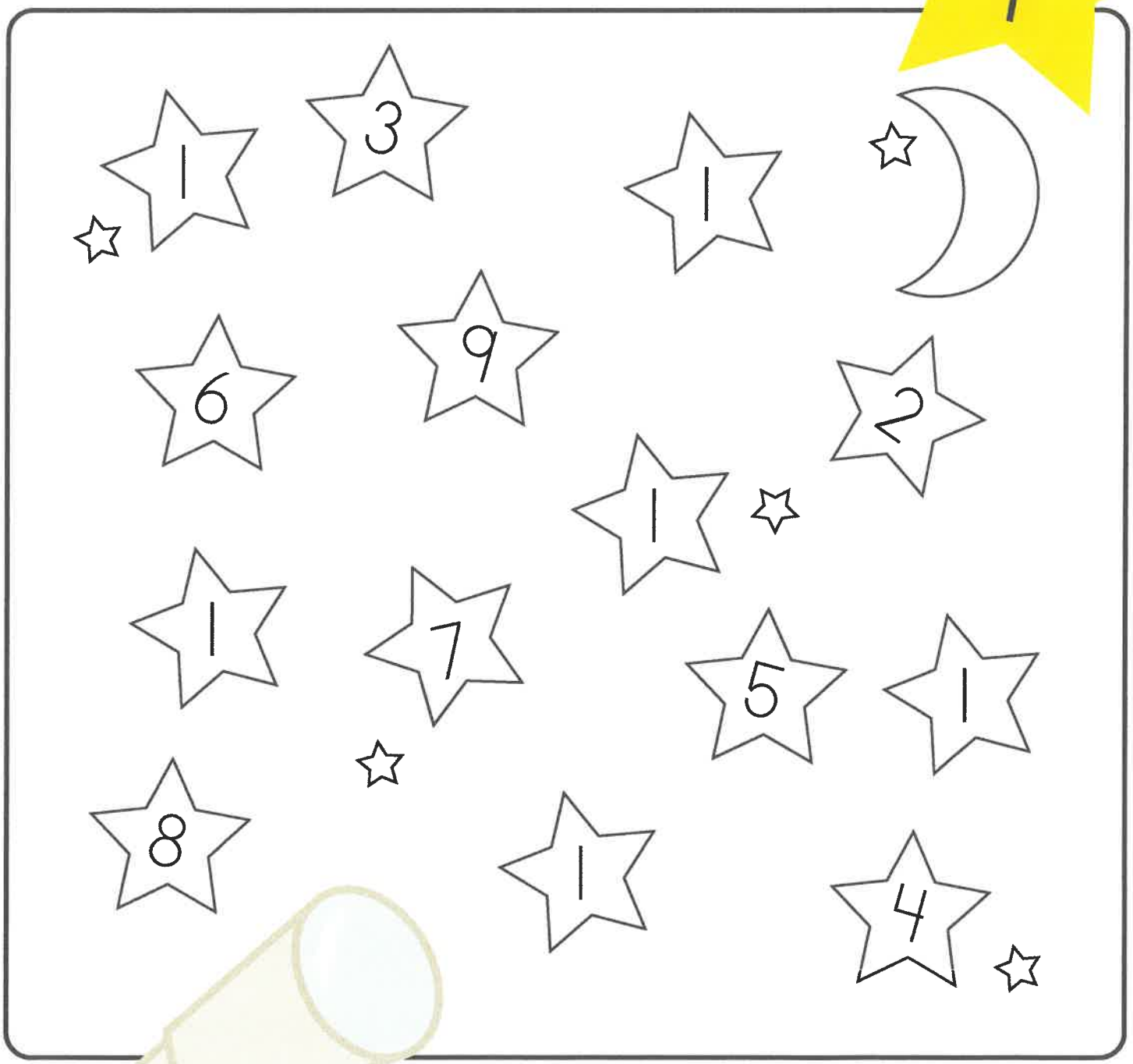

Color the stars with the number 1.

How many stars with the number 1 did you find? _____

Education.com

Find worksheets, games, lessons & more at education.com/resources
© 2007 - 2021 Education.com

SHAPES HUNT

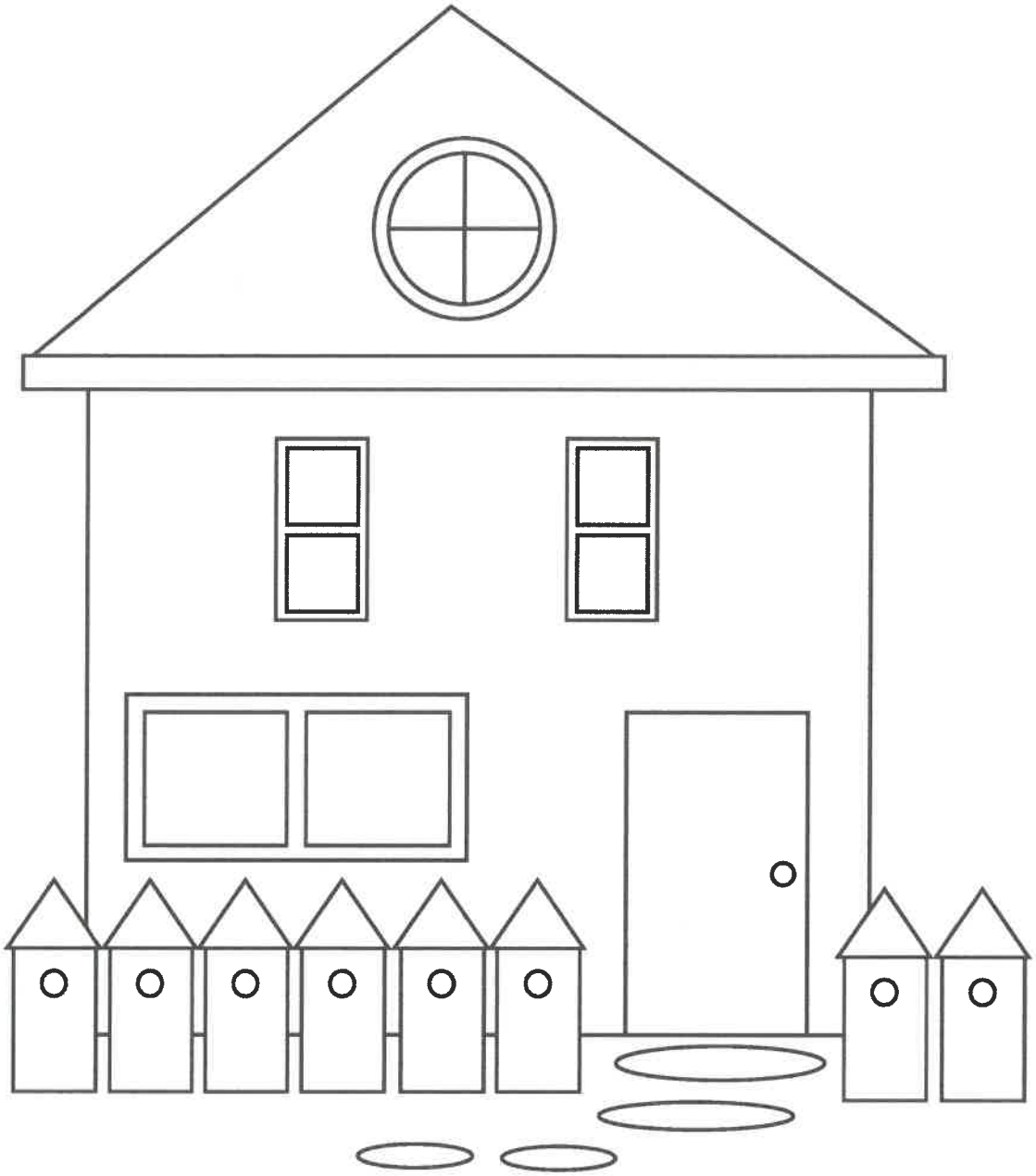

Find the shapes and color them in.

How many of each shape can you find?

- ☐ squares - yellow
- ☐ triangles - green
- ☐ ovals - red
- ☐ rectangles - blue
- ☐ circles - orange

education.com Copyright © 2012-2013 by Education.com

Reading a Map

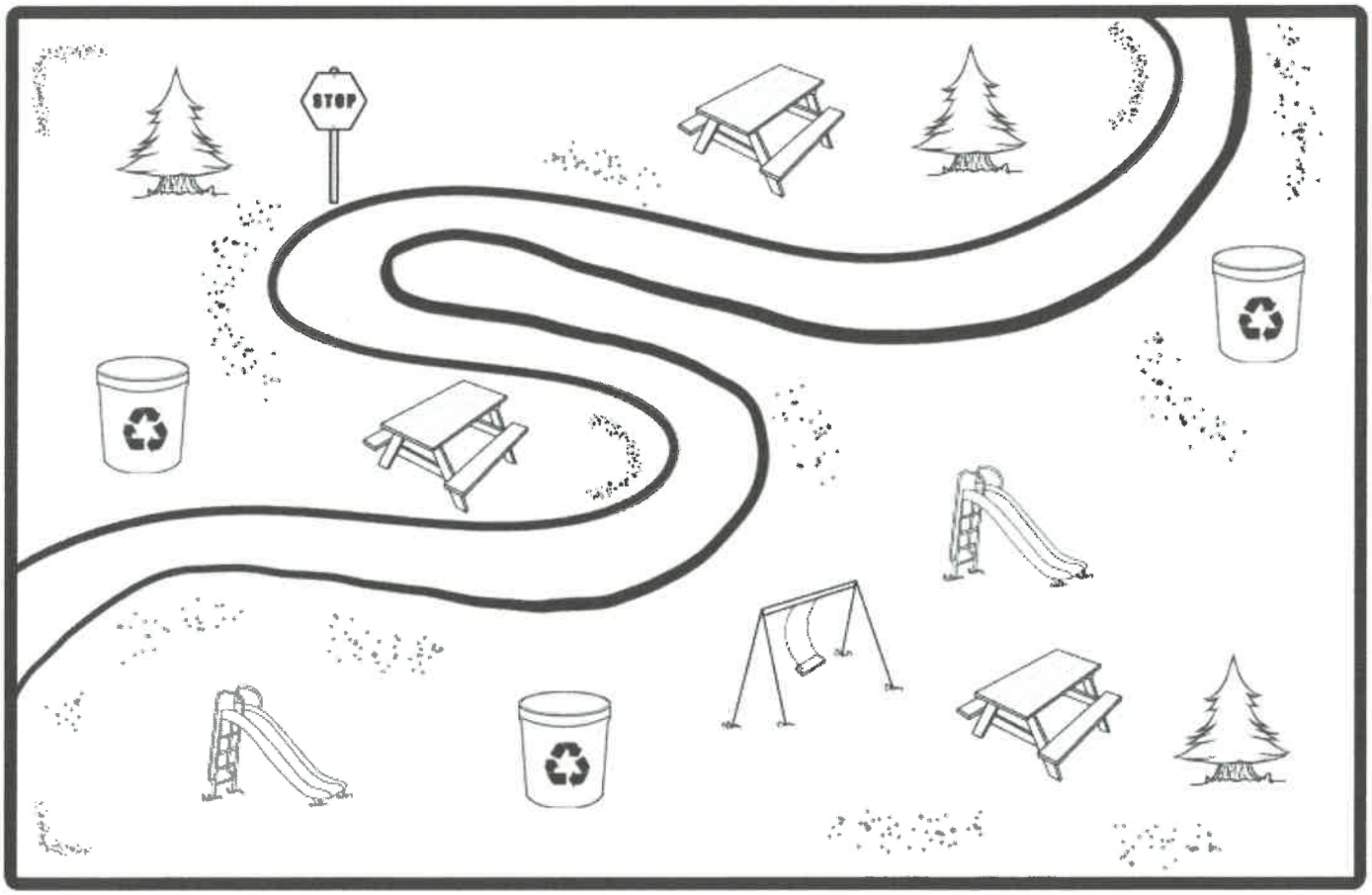

Study the map of the park. Then, complete the steps below.

1. How many picnic tables are in the park? _____
2. Draw a circle around the swings.
3. Color the trash cans blue.
4. Draw a triangle around the stop sign.
5. How many slides are in the park? _____

Map Key

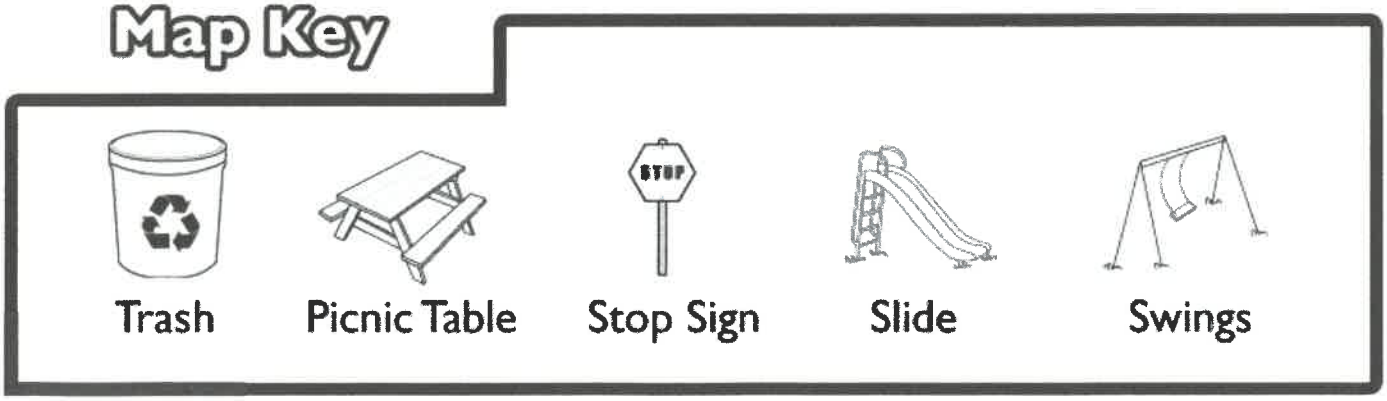

© 2007 - 2021 Education.com

Reading a Map

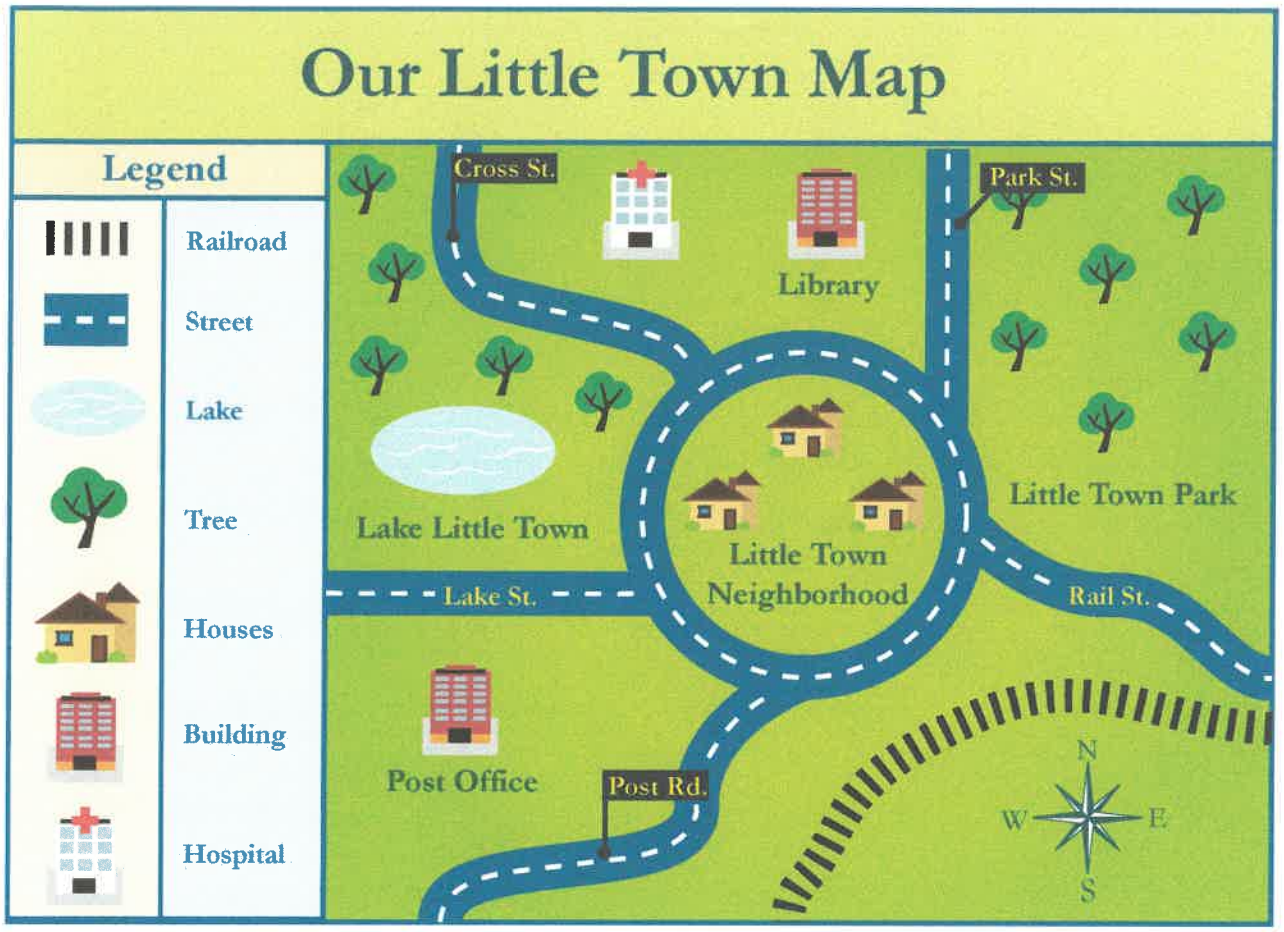

Study the map and use it to answer the questions below.

1. What is the title of this map?

_____

2. From the post office, is the lake north or south?

_____

3. If you are at the library, which direction do you go to the town neighborhood?

_____

4. What is west of Little Town Neighborhood?

_____

5. What building is east of the hospital?

_____

© 2007 - 2021 Education.com

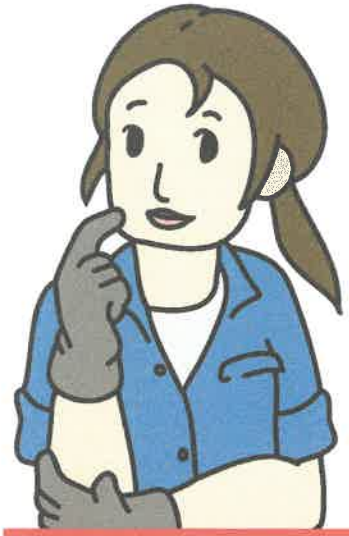

What Belongs Outside versus Inside?

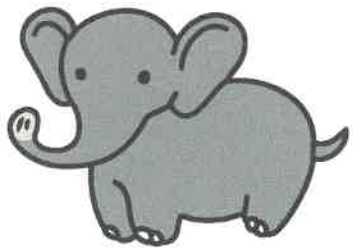

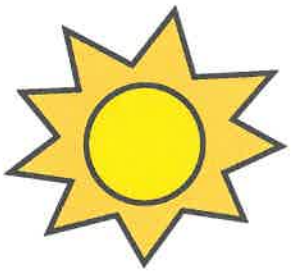

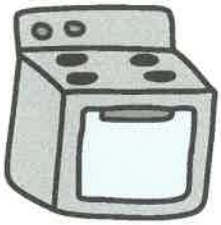

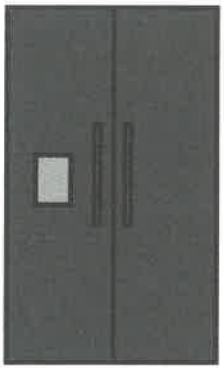

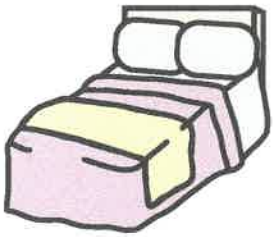

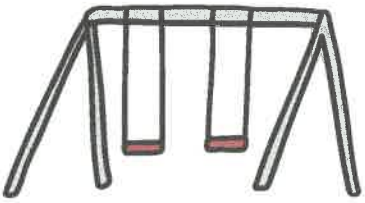

Can you help the construction worker?
Circle what belongs outside.
Draw a X over what does not belong.

© 2007 - 2021 Education.com

Sink or Float?

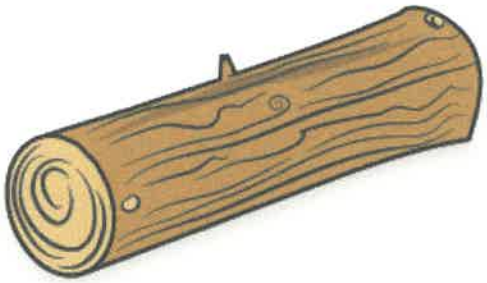

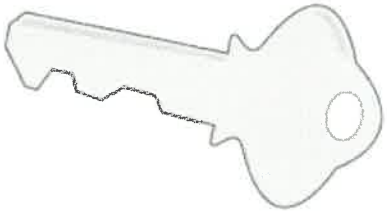

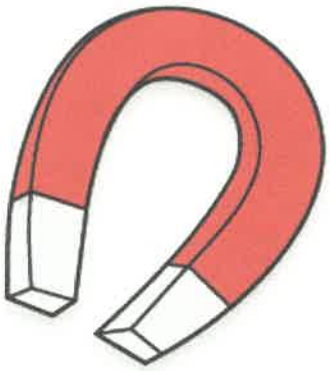

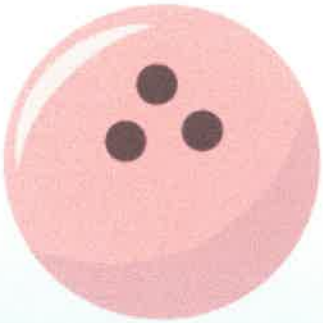

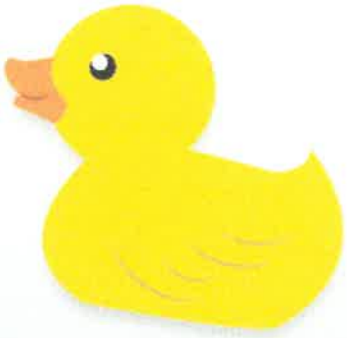

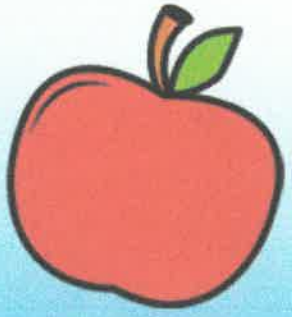

Circle the objects that can float and draw a square around the objects that would sink.

Copyright © 2012-2013 by Education.com

Sink or Float?

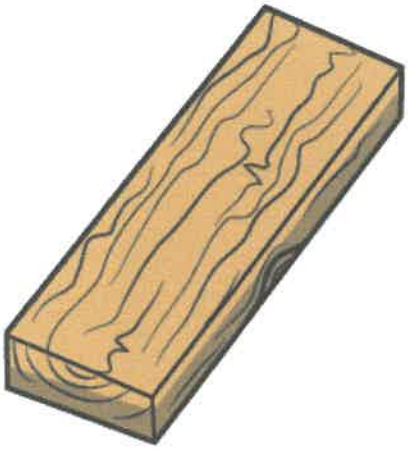

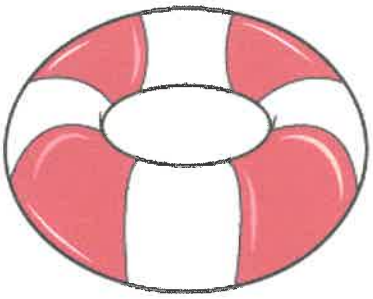

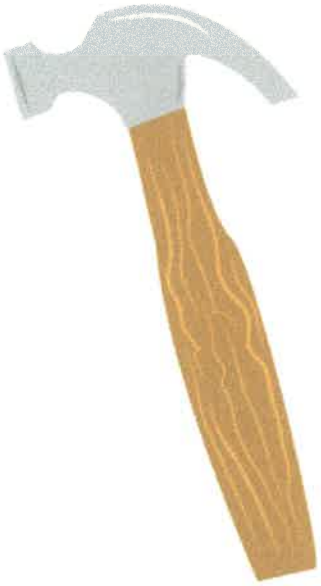

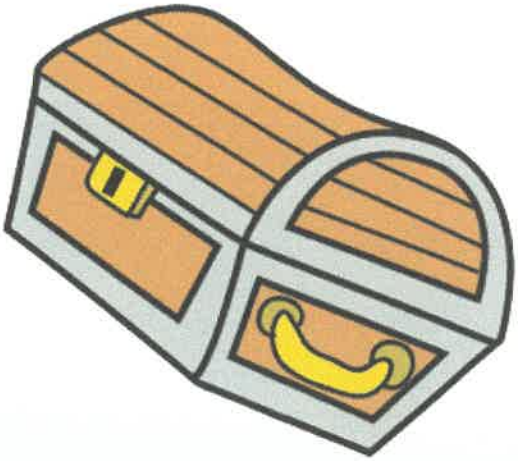

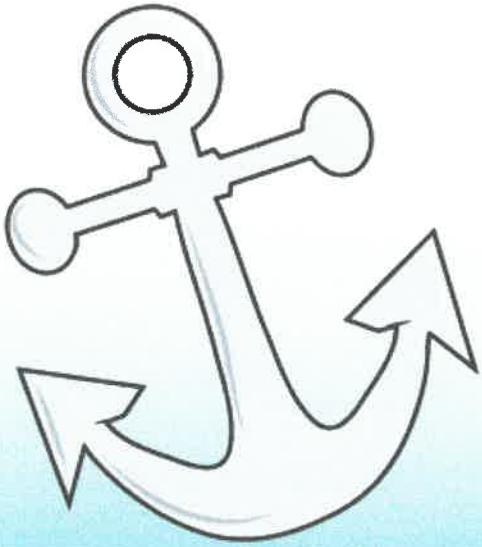

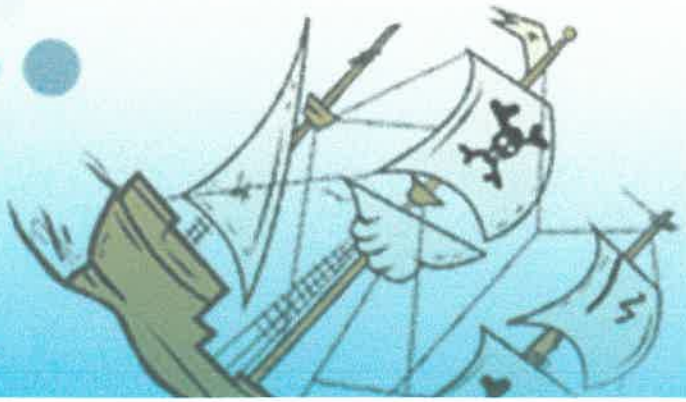

Arrrr maties! The pirate boat is sinking! Circle the objects that would float.

education.com
Copyright © 2012-2013 by Education.com
More worksheets at www.education.com/worksheets

All About Me...

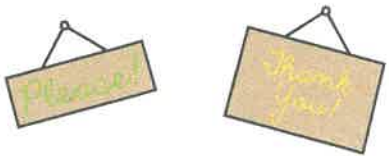

and my house rules!

What is an important rule in your home that you follow?

It can be something that your family believes or something that is enforced at home.

Make a poster for the rule below!

An example could be a sign saying: Please remove your shoes at the door.

Copyright © 2012-2013 by Education.com

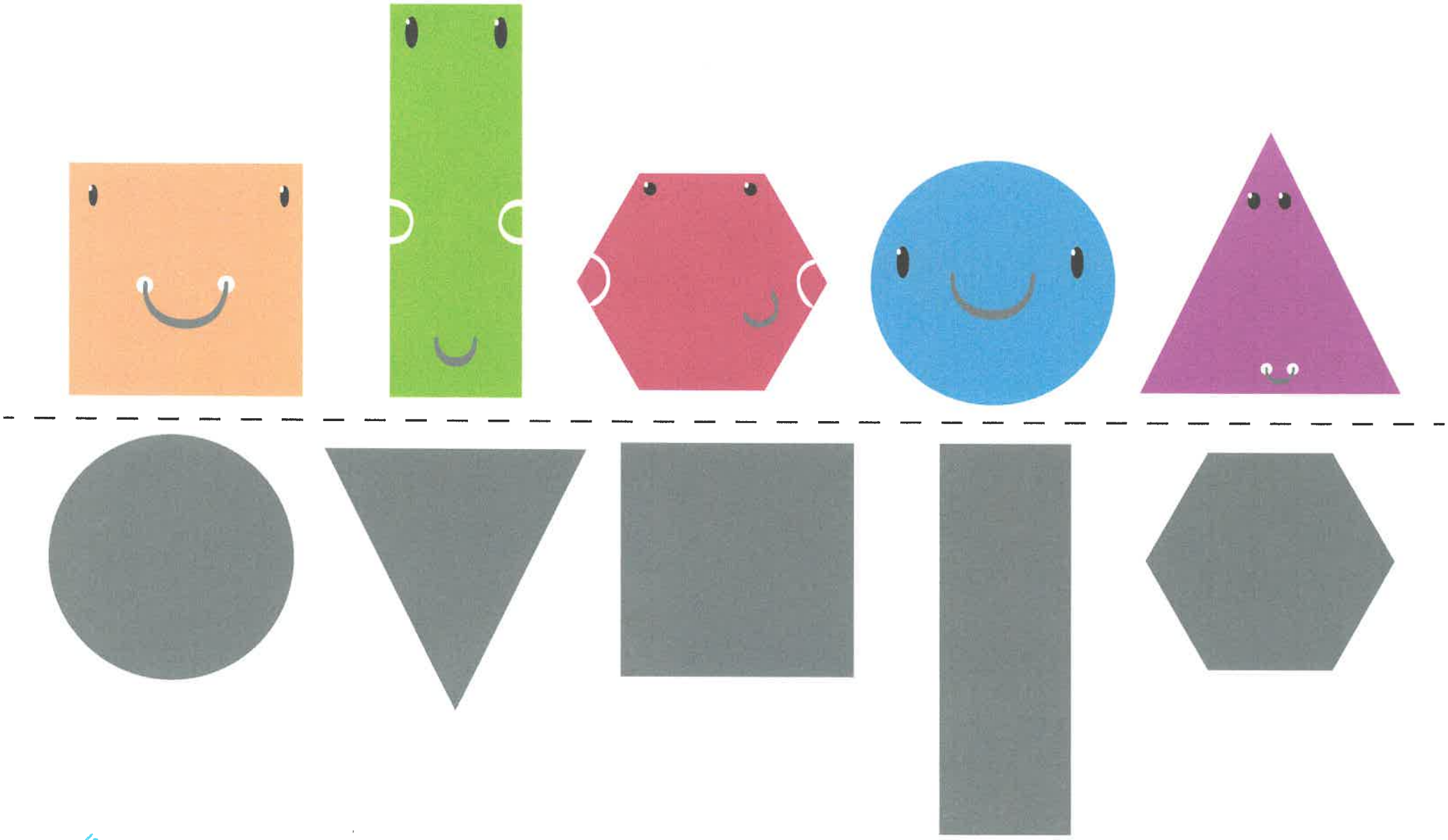

Education.com

Find worksheets, games, lessons & more at education.com/resources

© 2007 - 2021 Education.com

Kindergarten

Geometry & Counting

Counting Circles

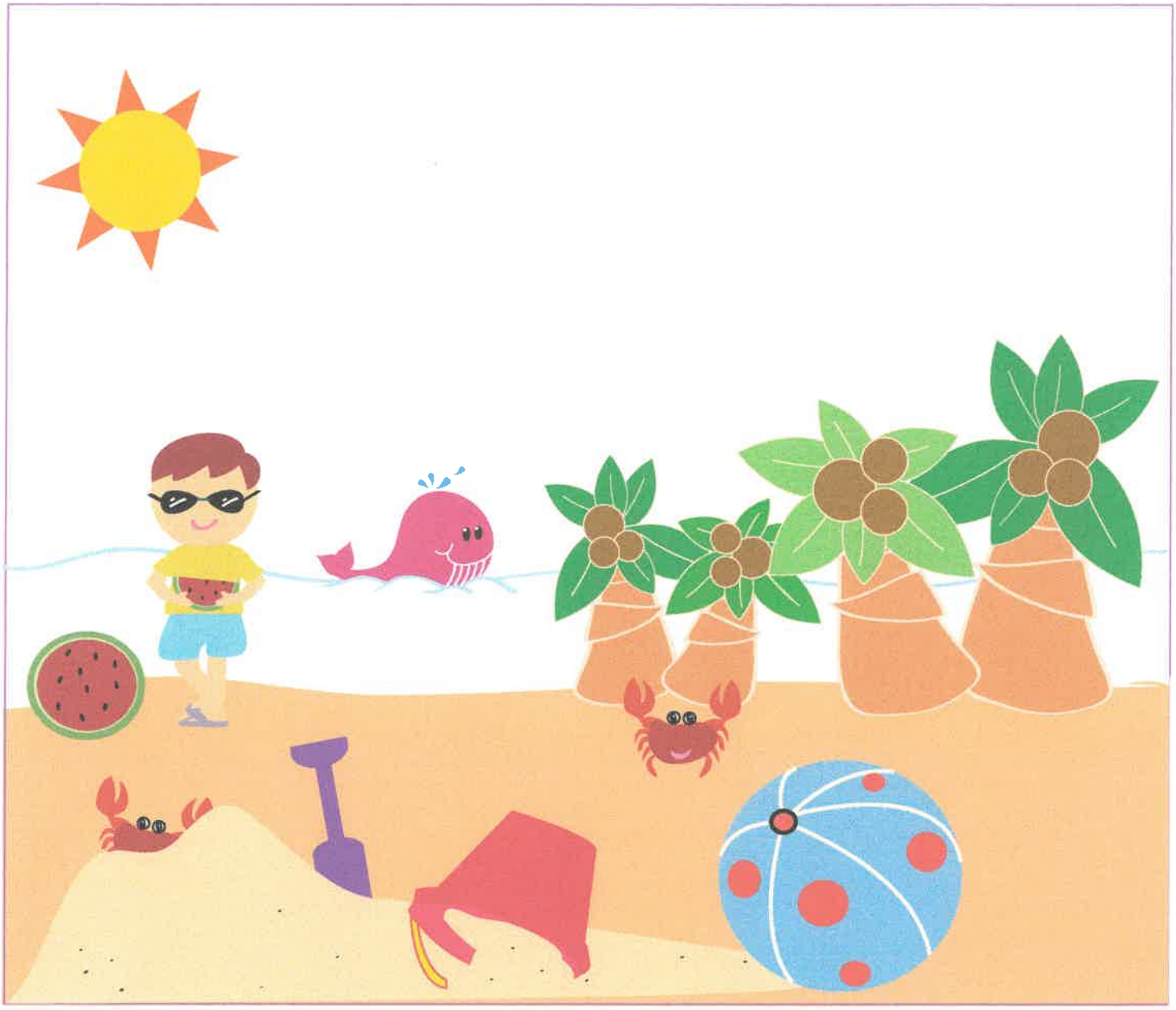

How many circles are there in this picture? Count them and write down the number below.

There are _____ circles in this picture.

education.com Copyright © 2010-2011 by Education.com

Patterns

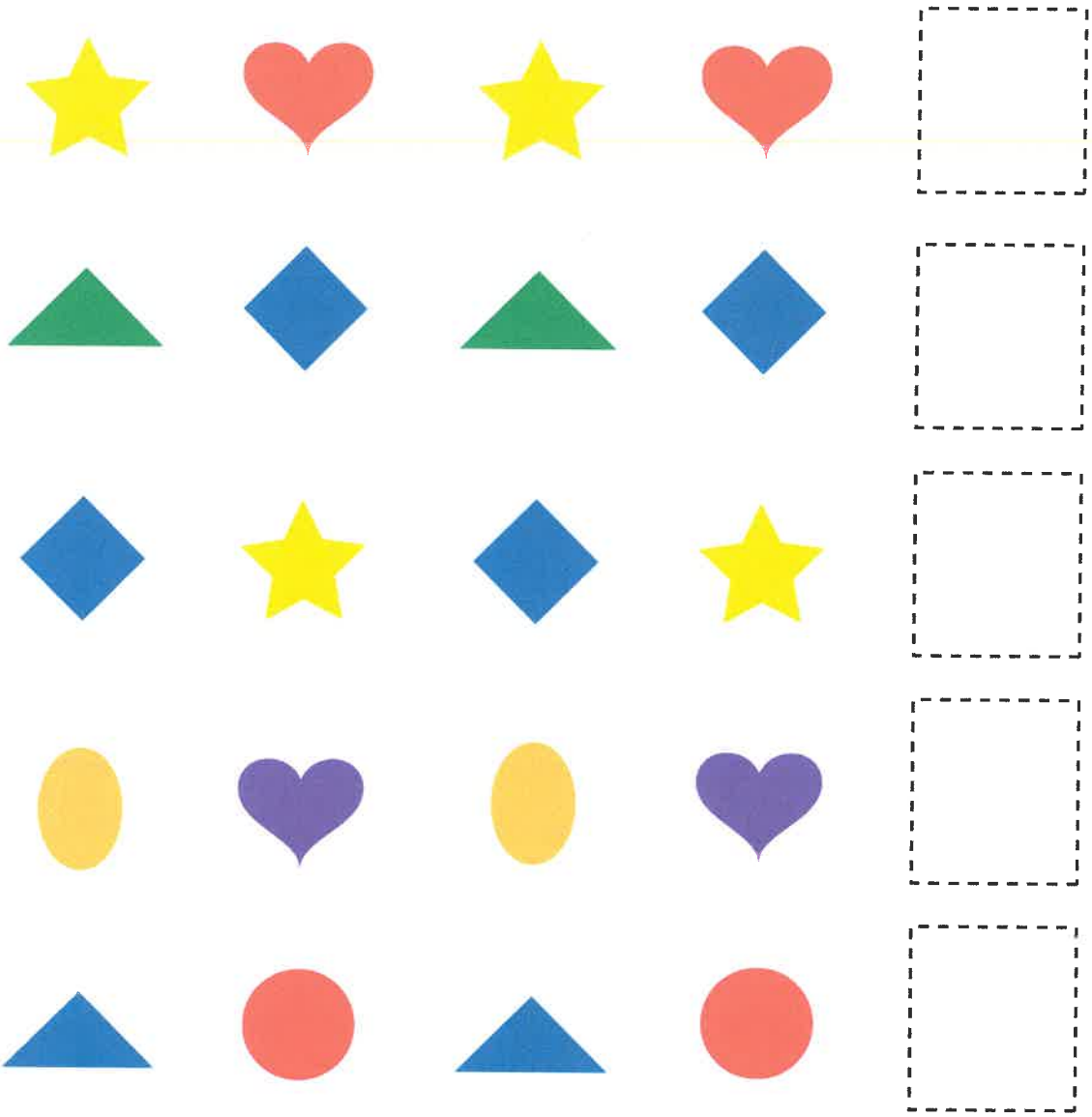

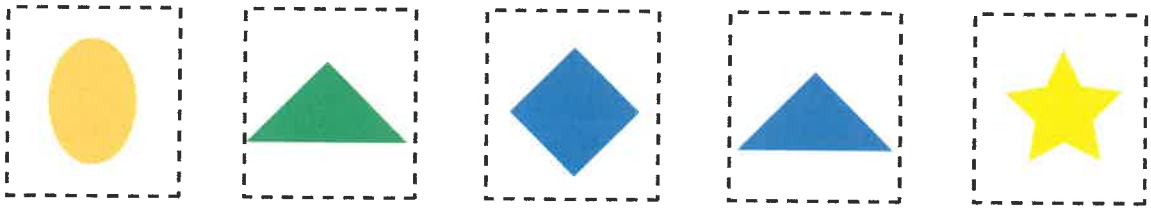

Cut out and glue the shapes at the bottom of the page to complete each pattern.

Copyright 2008-2009 Education.com

Created by : education.com
www.education.com/worksheet